Arwachin World School

WELCOME YOU!

Summer means happy times and good sunshine. It means going to the beach, going to Disneyland, having fun." What is this? "One benefit of Summer was that each day we had more light to read by."

Summer TIME

CLASS 3 SUMMER HOLIDAY HOMEWORK

"Success is the sum of small efforts repeated day in and day out".

Dear Parents,

Summer Vacation is a time for the children to enjoy and relax . These days are precious and valuable and can be made most from if judiciously used. We should always remind ourselves that children will not remember us for the gifts we shower upon them but will always cherish the time we spent with them. Its time to nurture young minds, inculcate moral values and narrate family anecdotes to keep them in touch with their roots.

Few tips to make the vacation a fruitful time for your child.

- **Encourage your child to take up yoga or any other form of healthy activity during the vacation.**
- **Involve children in household chores.**
- **Create a summer diary- Encourage your child to keep a summer diary, to paste photographs of special days and write about them.**
- **Enjoy walking with them in parks and appreciate nature.**

General Instructions:-

- **Bring holidays homework in a neatly decorated folder.**
- **We are not expecting a work of art completed by parents ,just help your ward and encourage him/ her to do the task themselves. Original work by the child shall be acknowledged.**
  Note :- / Homework will be assessed so do submit your holiday homework on mandatory basis.

English

- **Read story book Pinocchio from lesson 1 to 5 and write all words meaning in a scrap book And use any 12 words in your own sentences.**
- **Do page 1 to 25 in cursive writing book.**

Section A Sentences

Write sentence or not a sentence for each group of words. **(1pt)**

1. Sandy has a new bike. _____
2. The Grade 3 boys and girls. _____
3. Some books on the first shelf. _____

Section B Word order in sentence **(1pt)**

Rearrange the words in order to form a sentence.

1. Sam slowly to school. walked _____
2. won race. team My the _____
3. is easy Makaysha. for Math _____
4. Elijah Does pet? a have _____

Section C Kinds of sentences

Write statement, question, command or exclamation to tell the kind of sentence. **(1pt)**

1. Cut the apple into small pieces. _____
2. Jessie looks out the window of her house. _____
3. Sammy, are you going to the pool? _____
4. It's the day of the Carnival! _____
5. Open the window for her. _____

- **Make a chart on different type of sentences with examples on A3 size pastel sheet. Complete the given worksheet in your grammar notebook**

हिंदी

अब आगे लिखे रिक्त स्थान भरो।

1. भारत की संस्कृति बहुत .....है।
2. हिमालय दुनिया का सबसे ..... पर्वत है।
3. हिमालय से अनेक .....नदियाँ निकलती हैं।
4. ये नदियाँ देश को ..... रखती हैं।
5. भारत में अनेक ..... और .....लोगों ने जन्म लिया।

दिए प्रश्नों के उत्तर लिखिए

1. प्राचीन काल में भारत को क्या कहा जाता था ?
2. दूसरे देशों के लोग यहाँ क्या करने आते थे ?
3. भारत के उत्तर और दक्षिण में क्या-क्या है ?
4. भारत में कितनी ऋतुएँ होती हैं ?
5. हमें क्या ध्यान रखना चाहिए ?

2. निम्नलिखित शब्दों के बहुवचन में परिवर्तित करिए:-

एक वचन	बहुवचन
औरत	औरतें
कुत्ता	.....
तितली	.....
बंदर	.....
लड़का	.....
बकरी	.....
शेर	.....
पक्षी	.....
गाय	.....
सखी	.....

3. दिए गए शब्दों के विलोम शब्द लिखिए:-

सुबह - _____

आज - _____

गर्म - _____

सफ़ेद - _____

साफ़ - _____

4. दिए गए शब्दों के लिंग बदलिए:-

बेटा	.....	पति	.....
पुरुष	.....	युवक	.....
सुत	.....	लड़का	.....
नर	.....	काका	.....
दादा	.....	बच्चा	.....
पिता	.....	मोर	.....
श्रीमान	.....	भाई	.....

Maths

- Do Practice of book exercise from 1.1 to 1.9 in practice notebook.

- Learn tables 2 to 20.

- Complete the given Worksheet in maths Practice notebook

Q.1 Write all the numbers between:

i) 1007 and 1009 _____

ii) 2333 and 2335 _____

iii) 3554 and 3556 _____

vii) 55662 and 55667 _____ _____ _____ _____

2. Write the number next to each of the following numbers:

i) 5665 _____

ii) 12654 _____

3. Write the predecessor number

i) _____ 6745

ii) _____ 9876

4.Count by 5's. Write the next four numbers

i) 1280 _____ _____ _____ _____

ii) 9877 _____ _____ _____ _____

5. Counting by tens, write next 3 numbers

i) 1255 _____ _____ _____

ii) 5567 _____ _____ _____

6 . Write the greatest number of :

i) 4 digits _____

ii) 5 digits _____

iii) 2 digits _____

iv) 3 digits _____

7. Write the smallest number of :

i) 2 digits _____

ii) 3 digits _____

iii) 4 digits _____

iv) 5 digits _____

8. Give the place value of the underlined digit in the following numbers.

Number	Place Value
1<u>9</u>69	<u>900</u>

i) <u>2</u>896 _____

ii) 78<u>6</u>5 _____

iii) 2567<u>8</u> _____

iv) <u>6</u>7985 _____

v) 54<u>3</u>42 _____

9. Give the expanded form of the following numbers.

742 = 700 + 40 + 2

i) 2780 = _____

ii) 9875 = _____

iii) 16777 = _____

iv) 29992 = _____

v) 89987 = _____

10. Give the compact (Shirt)[66]form of numbers.

i) 1000 + 400 + 40 + 5 = _____

ii) 10000 + 600 + 60 + 3 = _____

iii) 50000 + 5000 + 500 + 50 + 5 = _____

iv) 80000 + 7000 + 500 + 40 + 1 = _____

v) 90000 + 20 + 1 = _____

11. Put the correct sign > or < or =.

i) 1182 _____ 2000

ii) 2587 _____ 507

iii) 4 X 1000 _____ 4000

iv) 45 X 100 _____ 2233

v) 98786 _____ 99999

12. How many four digit numbers can be formed using 7, 8, 0, 2 only once in a number?

a) 4 b) 3
c) 9 d) None of these

13. Which of the following is correct?

a) Five hundred twenty one - 521
b) Seven hundred twenty - 702
c) Two hundred fifty two - 525
d) None of these

14. Which place value will determine larger number of the two?

7259 7952
a) Ones b) Hundred
c) Tens d) Thousand

15. Four friends are playing a number game. Each of them are writing favorite number. Who wrote the least number?

Bob	Kathy	John	Ryan
5671	7295	5525	8970

a) Kathy b) Bob
c) Ryan d) John

16. The number having ‘4’ in the hundreds place, ‘7’ in the ones place and ‘2’ in the tens place, then what is the number?

a) 345 b) 472
c) 427 d) 274

17. Ryan wrote a number on the black board as shown below.

8__79

18. If it is formed from four different digits, then which number could be places in the gap to make it the biggest number?
a) 0 b) 7
c) 8 d) 9

19 Which number has a 5 in the tens place and 9 in the hundred place?

a) 75853 b) 89952
c) 99552 d) 88888

20. what is the value of 2 in **72875**?

a) 2000 b) 20000
c) 20 d) 200

Social science

1. Paste pictures showing the following things that harm the environment-

a . smoke from vehicles

b . fumes from factories

c . cutting tress

d. using polythene bags

2. Draw a picture and write a slogan to inspire people to save the environment.

The Solar System

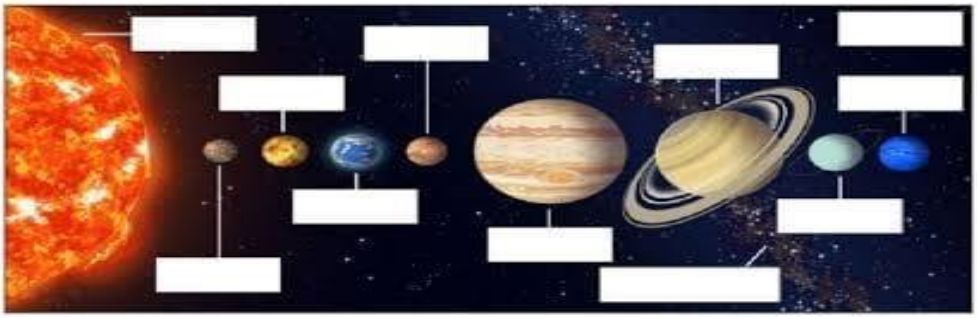

Drag and drop the words in the word bank provided to label the picture.

Jupiter Mars Neptune Earth Saturn Uranus The Sun

outer space Venus The Milky Way Mercury

Match each planet with the information about it.

Mercury	is the largest planet.
Venus	has rings of rock and ice.
Earth	is the furthest planet from the sun.
Mars	is the coldest planet.
Jupiter	is also called the Red planet.
Saturn	is the second closest planet to the Sun and the closest to Earth. It is the hottest.
Unanus	is the only planet where live exists.
Neptune	is the closest planet to the Sun.

Science

- **Learn chapter 1 and chapter 2**
- **Make flash cards of living and nonliving things and paste it.**
- **Make a collage on different animals and their specific features for feeding on a A4 size sheet.**

- **Make a model of kutcha and pucca house.**

Living and Nonliving Things

Worksheet 1

Fill in the blanks with correct answers.

1. _____ things can breathe.
a) Living b) Nonliving

2. _____ things do not eat.
a) Living b) Nonliving

3. Car is an example of _____ thing.
a) living b) nonliving

4. _____ things can grow and change.
a) Living b) Nonliving

5. Plants, trees and animals are _____ things.
a) living b) nonliving

6. Balls, bats and clothes are _____ things.
a) living b) nonliving

7. _____ things can sense.
a) Living b) Nonliving

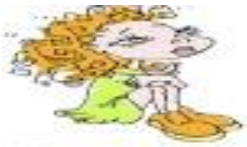

Name: _____

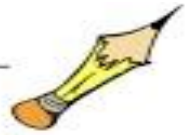

Is it Living or NonLiving?

Directions: Read the words in the box below. Think about whether they are living things or nonliving things. Write the words in the proper columns.

living things	nonliving things
1.	1.
2.	2.
3.	3.
4.	4.
5.	5.
6.	6.
7.	7.
8.	8.

scarf	banana	plate	light
rocket	whale	fly	cactus
chair	bowl	girl	basket
daisy	onion	ivy	candle

- **Art**

My Art Book- Complete pg.no 6 to 9

Art & Craft Book- Complete Pg.no 4 to 8

3.) Activity- Candle Decoration:-
Material Required:-
*** 1 candle**
*** Cello tape / Fevicol**
*** Ribbon / decorative material**
YouTube Link for reference :-
https://youtu.be/fg8RKIniNJ4

Computer

Q- 1 Make the model of computer

Q-2 Make a chart of input and output device .

Q-3 Learn the work done in the notebook and book.

Q-4 Learn and write advantages and dis advantages of computer

Art Integrated Activity

English and Maths

Although Roman numerals are not used frequently today it's important for children to see numbers represented in different ways write following points about Roman numerals on the basis of their origination,history,various uses and learning the basics.

- **Make a spiral booklet of A4 size and write about journey of Roman Numerals. And also show all seven basic symbols using different creative manners of Roman numerals and make up a sentence using all symbols to learn all tricky symbols example**

I values **X**ylo **P**hones **L**ike **C**ats **D**evour **M**ilk **. And write three basic rules of Roman numbers with examples.**

- **Make any one (a board game or a clock)**

For Roll no. 1 to 15 Snake and Ladder with dice(using roman number.

- **For Roll no. 16 to 36 a wall Clock Using roman symbol**

Hindi and Social Science

A3 आकार की शीट पर पर्यावरण को नुकसान पहुंचाने वाली निम्नलिखित चीजें दिखाते हुए चित्र चिपकाएं-

*** वाहनों से निकलने वाला धुआं**

*** फैक्ट्रियों से निकलने वाला धुंआ**

*** पेड़ काटना**

*** पॉलीथिन बैग का प्रयोग**

2.)

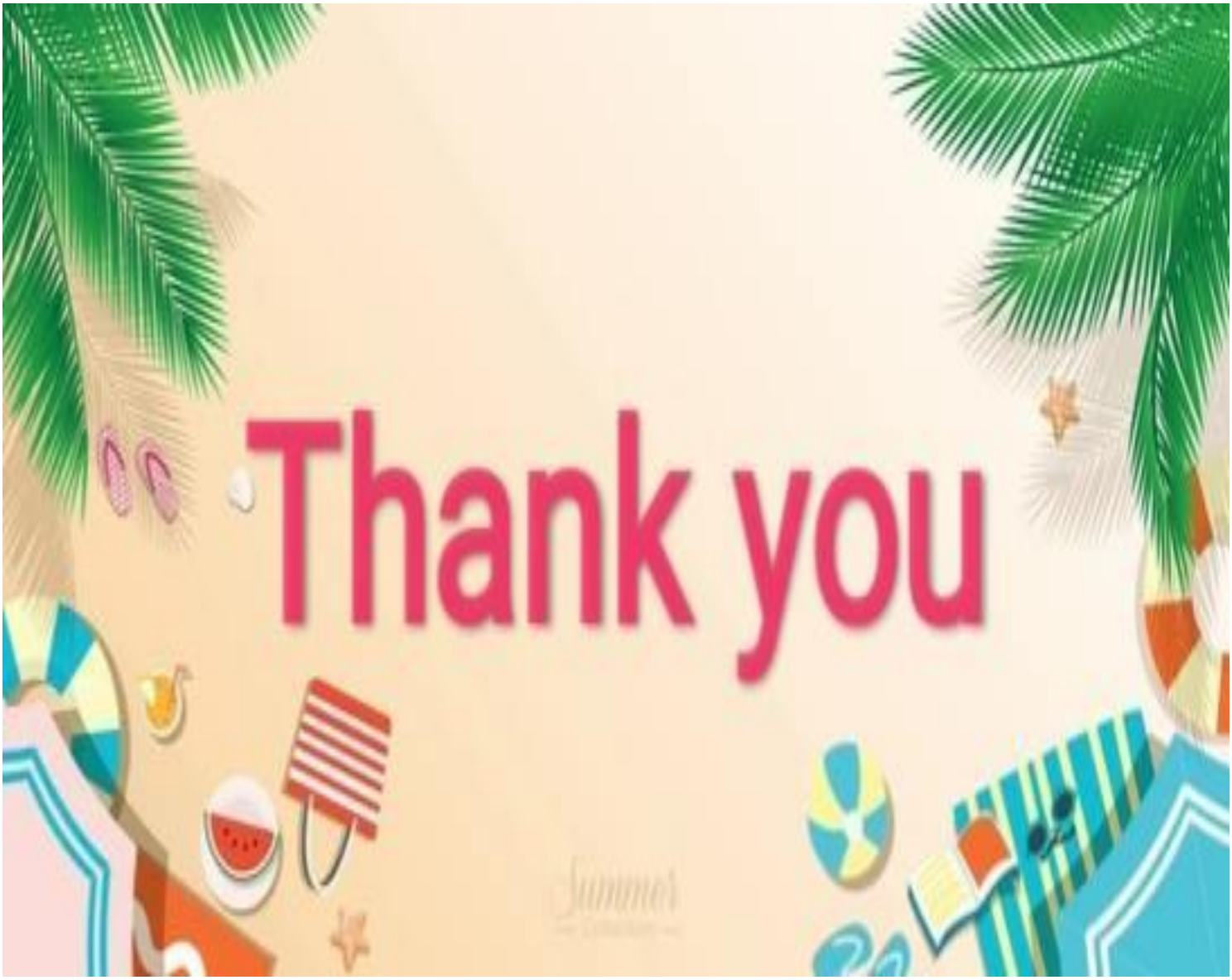

पर्यावरण बचाने के लिए लोगों को प्रेरित करने के लिए एक पोस्टर बनाएं और एक नारा लिखें।

Thank you